Grade Five Worksheet 1

1.

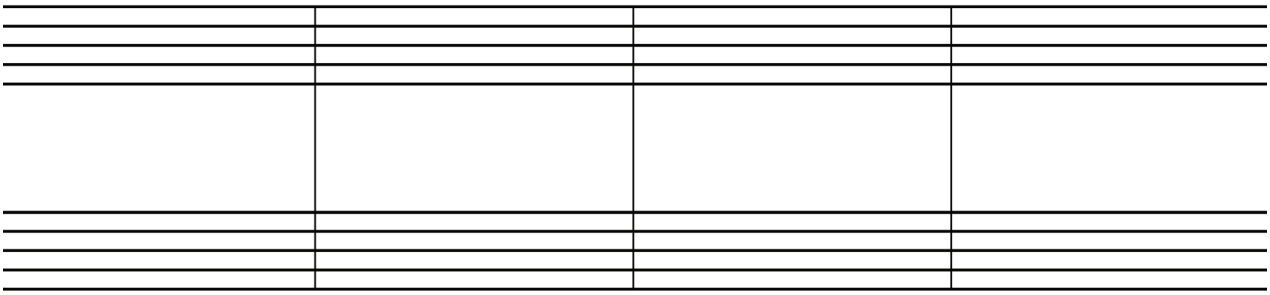

On the staff below:'

   A. Draw a brace, treble clef, bass clef, and a double bar line to complete the grand staff.

   B. Draw a whole note in both the staffs on the following lines or spaces.

2.

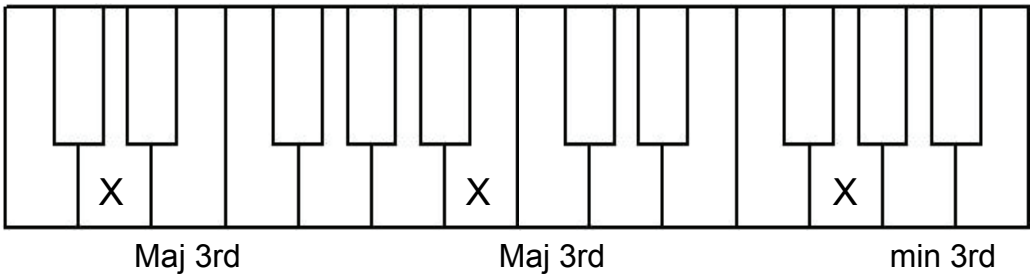

Draw an X on the key that is the correct interval above the given key.

3. Start on F, and write the order of sharps.

   F# _____# _____# _____# _____# _____# _____#

4. Start on B, and write the order of flats.

   Bb _____b _____b _____b _____b _____b _____b

5.

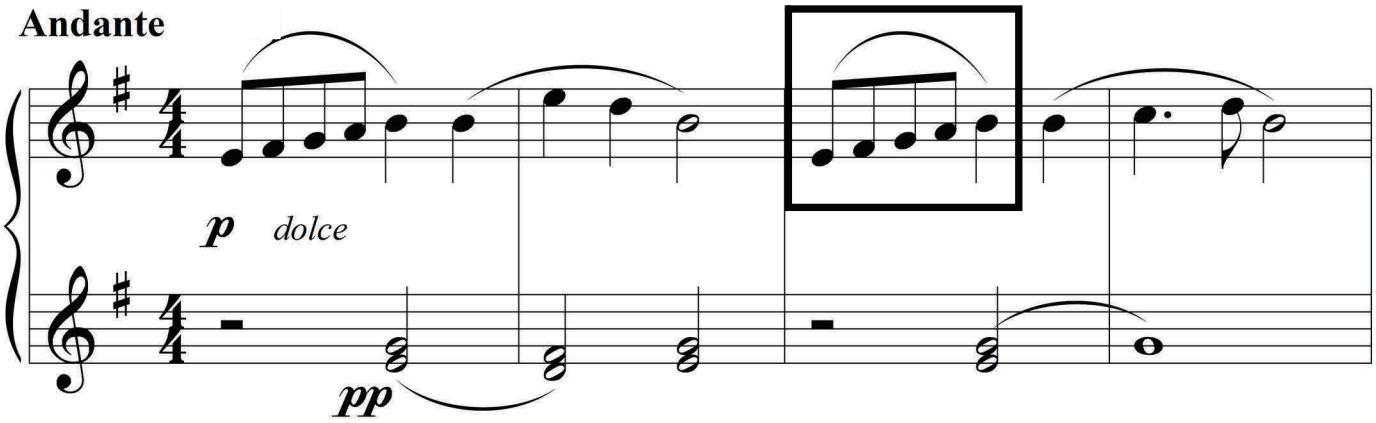

For the musical example below.

   A. Circle the tied notes.

   B. Are the notes in the box to be played legato or staccato? _____

Grade Five Worksheet 2

1.

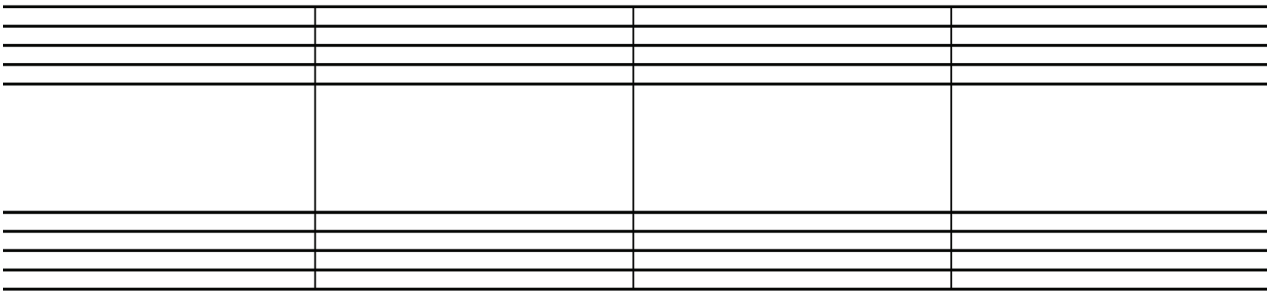

On the staff below:'

   A. Draw a brace, treble clef, bass clef, and a double bar line to complete the grand staff.

   B. Draw a whole note in both the staffs on the following lines or spaces.

2.

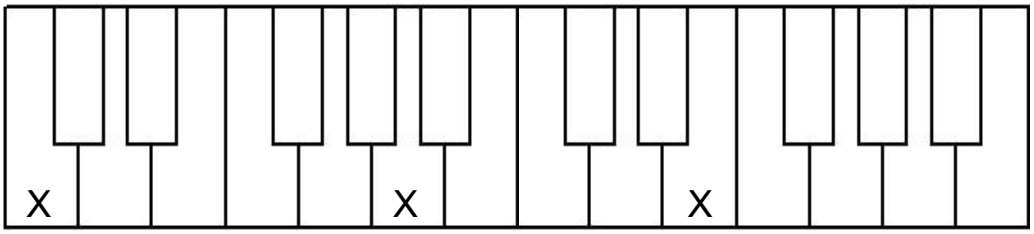

Draw an X on the key that is the correct interval above the given key.

min 3rd Maj 3rd Maj 3rd

3. Start on F, and write the order of sharps.

F# ____# ____# ____# ____# ____# ____#

4. Start on B, and write the order of flats.

Bb ____b ____b ____b ____b ____b ____b

5.

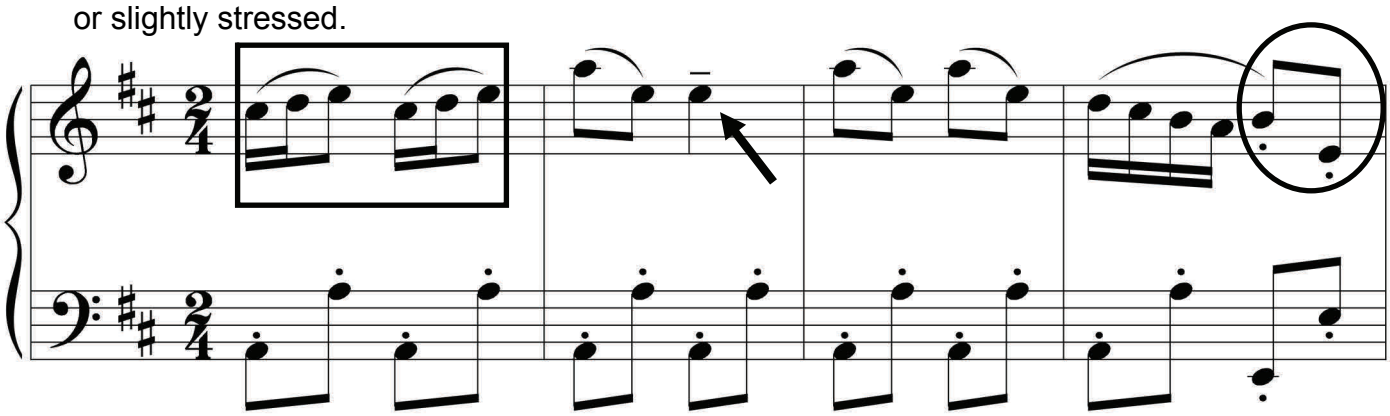

On the musical example below.

   A. The notes in the box should be played legato or staccato? _____

   B. How are the notes in the circle to be played? _____

   C. The note the arrow is pointing to should be played short and detached or slightly longer or slightly stressed.